Name:_____ **Basic Skills**

Date:_____ **Relations and Functions**

Correctly list the domain and range of the relation.

1. $(0,6), (0,-6), (1,5), (1,-5)$

Domain:_____

Range:_____

2. $(1,4), (2,4), (3,4), (4,4)$

Domain:_____

Range:_____

3. $(0,6), (2,6), (4,-3), (5,1)$

Domain:_____

Range:_____

4. $(0,-6), (2,-4), (4,-2), (6,0)$

Domain:_____

Range:_____

Use the Dr. Phil and Vertical Line tests to illustrate whether the relation is a function. Be sure to specify if it is a function or not!

7.

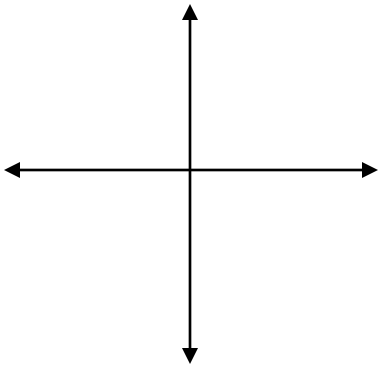

$(1,-2), (2,0), (3,2)$

Input	Output

8.

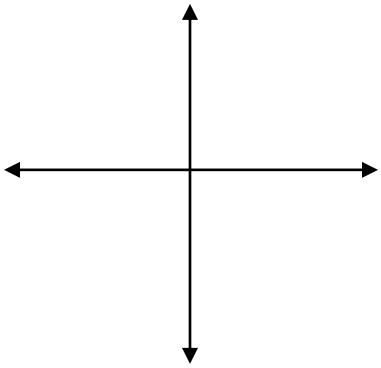

$(1,4), (2,4), (3,5), (4,6)$

Input	Output

9.

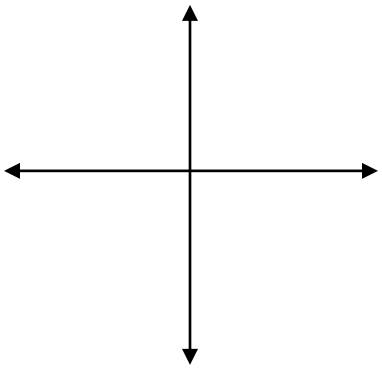

$(0, -6,), (2, -4), (2, -5), (6,0)$

Input	Output

10.

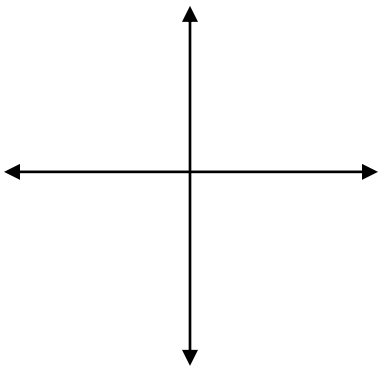

$(1,4), (2,4), (3,6), (4,8)$

Input	Output